Name: _____

Counting by 4s

a.

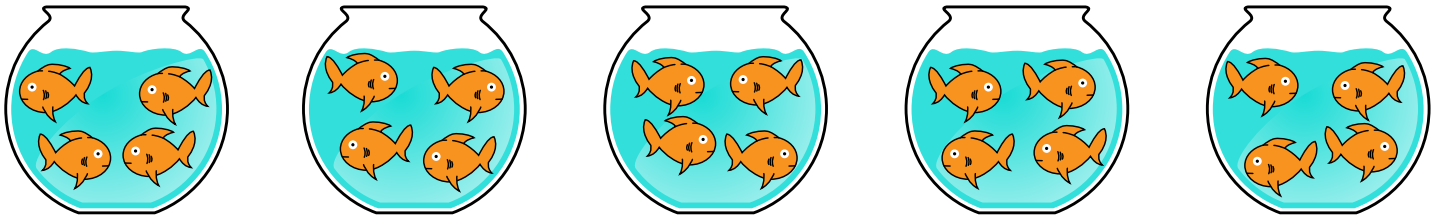

Find the total number of fish by counting by 4s.

4 8

_____ _____ _____ _____ _____

b. Find the total number of flowers by counting by 4s.

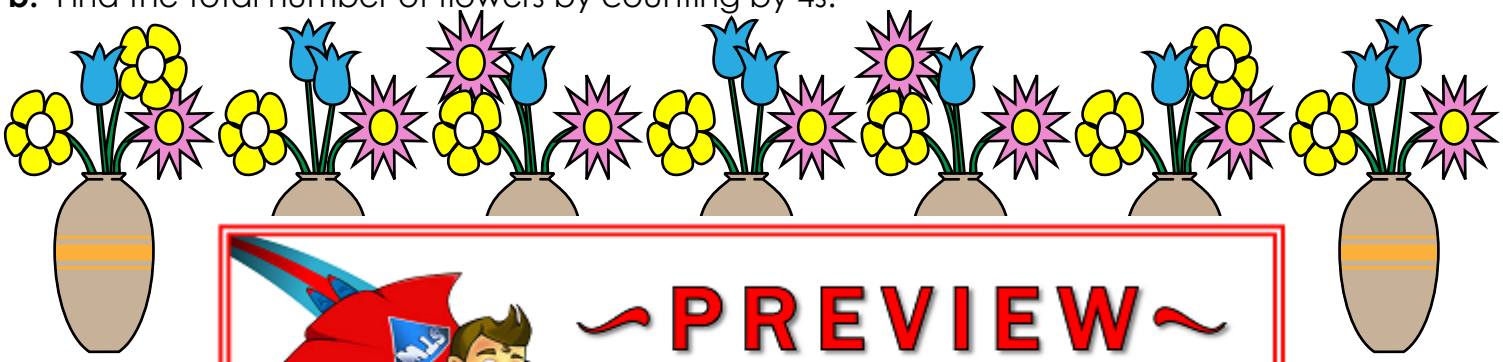

_____ _____

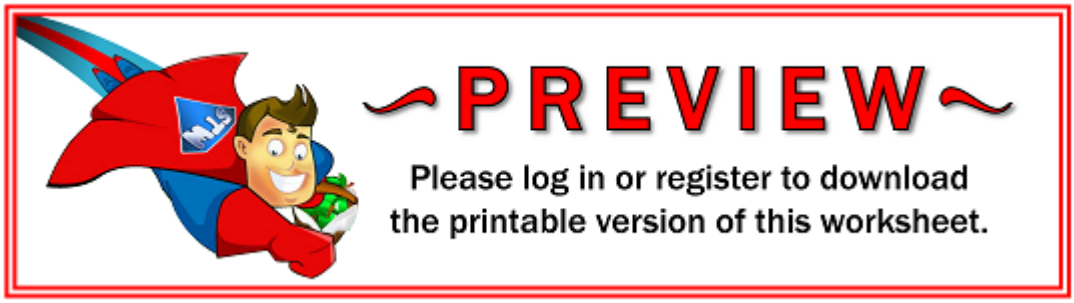

c.

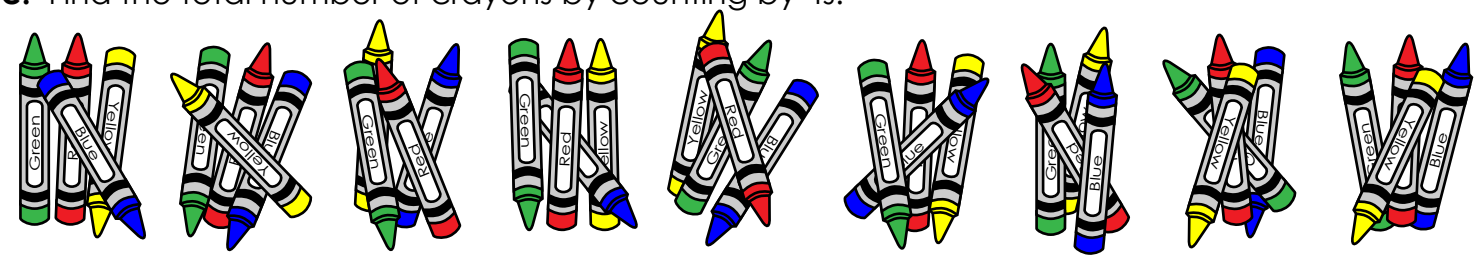

Find the total number of crayons by counting by 4s.

_____ _____ _____ _____ _____ _____ _____ _____ _____

d.

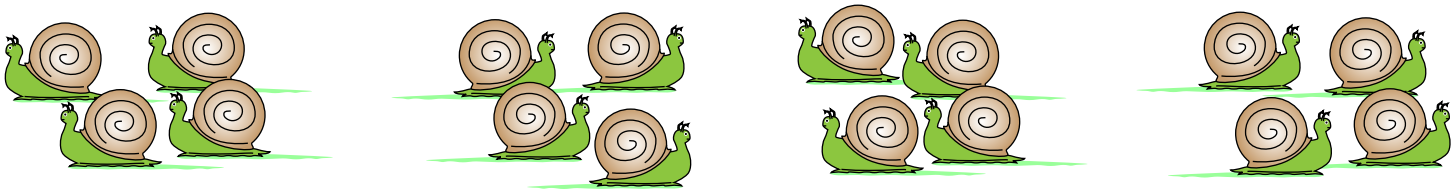

Find the total number of snails by counting by 4s.

_____ _____ _____ _____

ANSWER KEY

Counting by 4s

a.

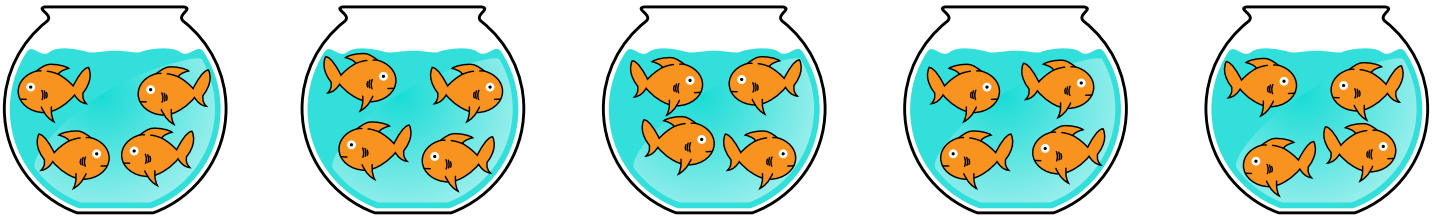

Find the total number of fish by counting by 4s.

4 8 12 16 20

b. Find the total number of flowers by counting by 4s.

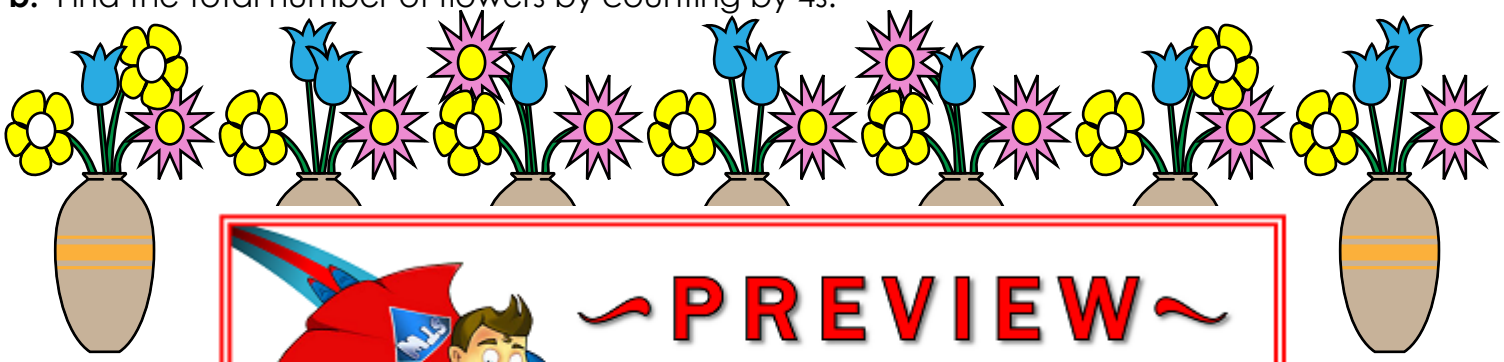

4 28

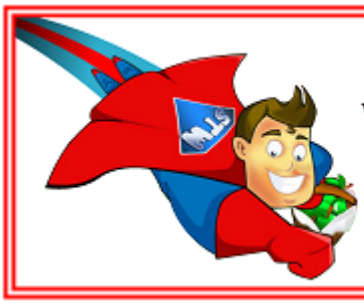

~PREVIEW~

Please log in or register to download the printable version of this worksheet.

c.

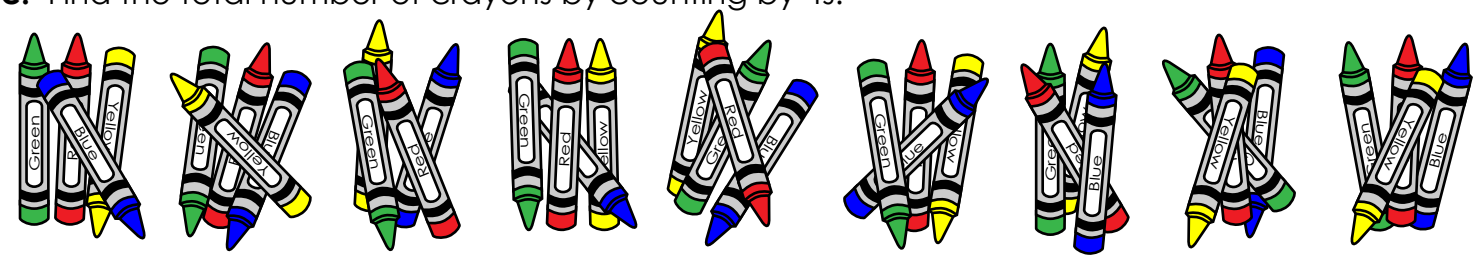

Find the total number of crayons by counting by 4s.

4 8 12 16 20 24 28 32 36

d.

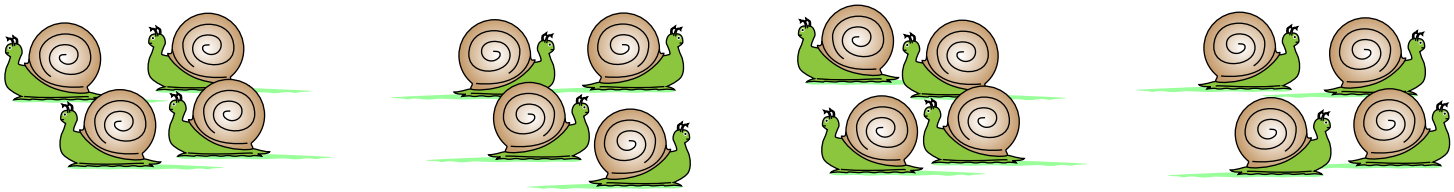

Find the total number of snails by counting by 4s.

4 8 12 16